Addition story problems

Fully aligned to the new common core standards

K.OA.1 & K.OA.2

standards labeled on each page

Name_____ Date_____

Tad's Bug Jar

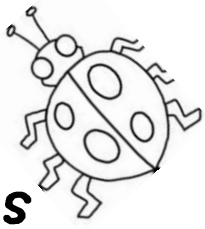

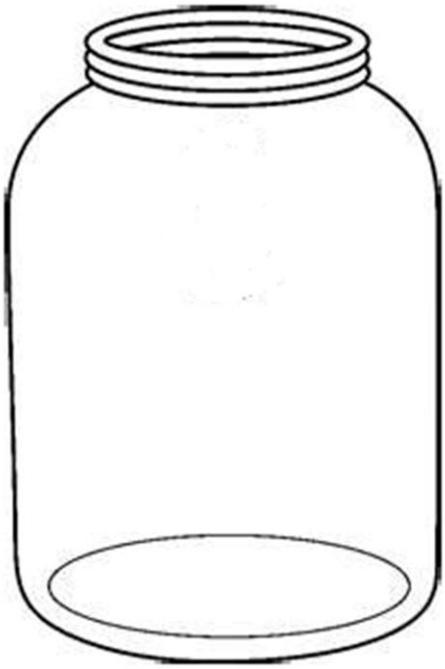

Tad put 5 ladybugs in his bug Jar. Tad's sister put 3 more ladybugs in Tad's jar. How many bugs does Tad have in all?

My Picture:

My Tally/Graph Chart:

My Equation:

_____ + _____ = _____

My Answer:

_____ bugs

©Tara West 2012

K.OA.2

Name_____ Date_____

Frosty's Buttons

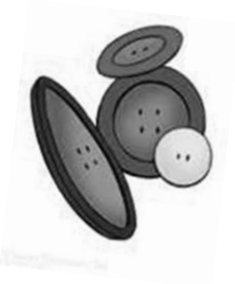

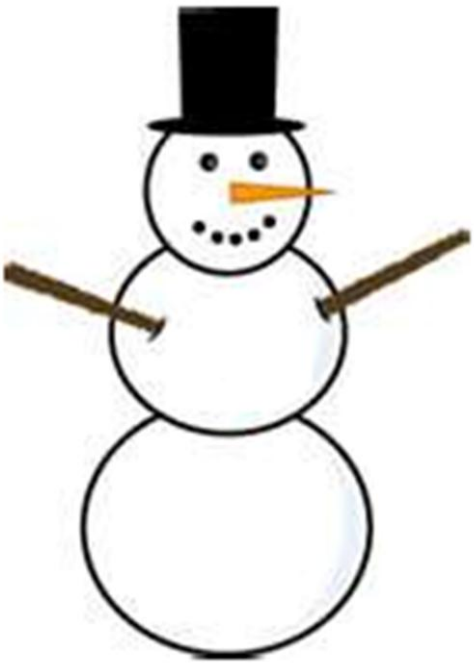

Jack put 3 buttons on Frosty. Ben put 3 more buttons on Frosty. How many buttons are on Frosty in all?

My Picture:

My Tally/Graph Chart:

My Equation:

_____ + _____ = _____

My Answer:

_____ buttons

©Tara West 2012

K.OA.2

Name_____ Date_____

Frog Splash

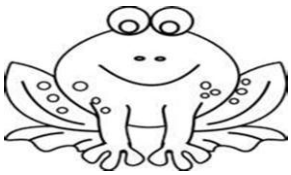

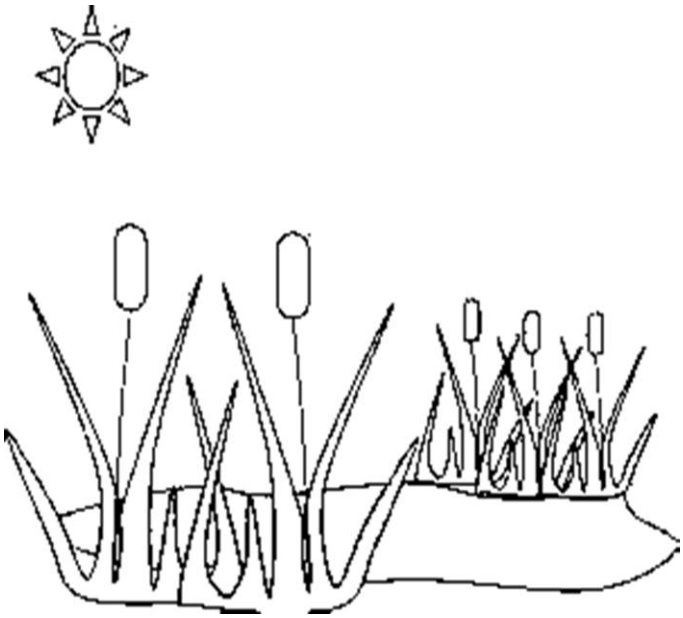

One sunny day 4 frogs jumped in the pond. Later that day 2 more frogs jumped into the pond. How many frogs are in the pond all together?

My Picture:

My Tally/Graph Chart:

My Equation:

_____ + _____ = _____

My Answer:

_____ frogs

K.OA.2

©Tara West 2012

Name_____ Date_____

Counting Cars

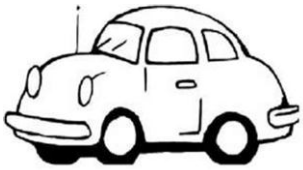

Kim saw 3 red cars pass by her house. Kim saw 3 blue cars pass by her house. How many cars did Kim see all together?

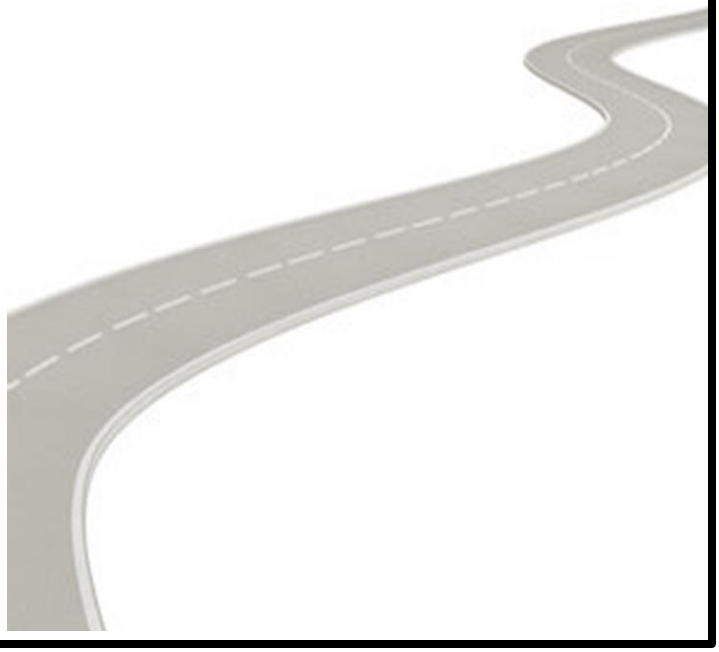

My Picture:

My Tally/Graph Chart:

My Equation:

_____ + _____ = _____

My Answer:

_____cars

K.OA.2

©Tara West 2012

K.OA.1.

Name_____ Date_____

Lily Pad Addition

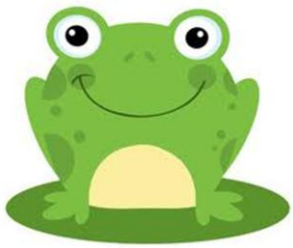

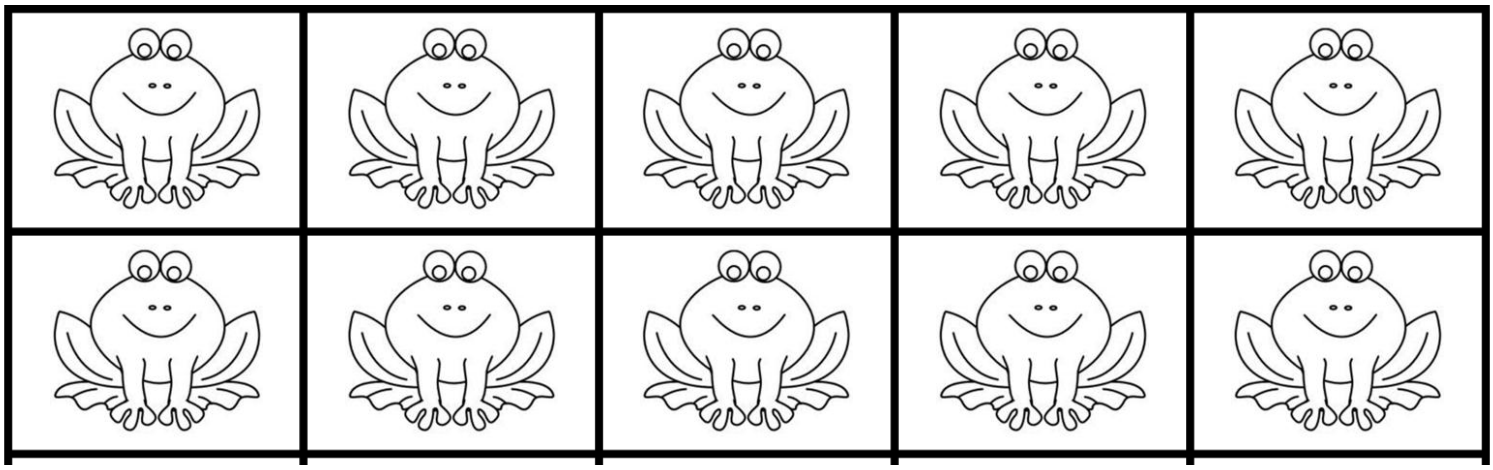

Directions: Use the frog picture cards to solve the addition problems.

1. 4 + 3 = _____ 2. 6+ 3 = _____

3. 4 + 1 = _____ 4. 6 + 4 = _____

5. 2 + 3 = _____ 6. 2 + 0 = _____

7. 6 + 1 = _____ 8. 7 + 2 = _____

9. 5 + 5 = _____ 10. 9 + 1 = _____

©Tara West 2012

K.OA.1

Name_____ Date_____

Diggin' For Bones

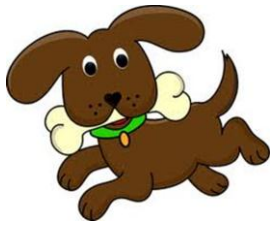

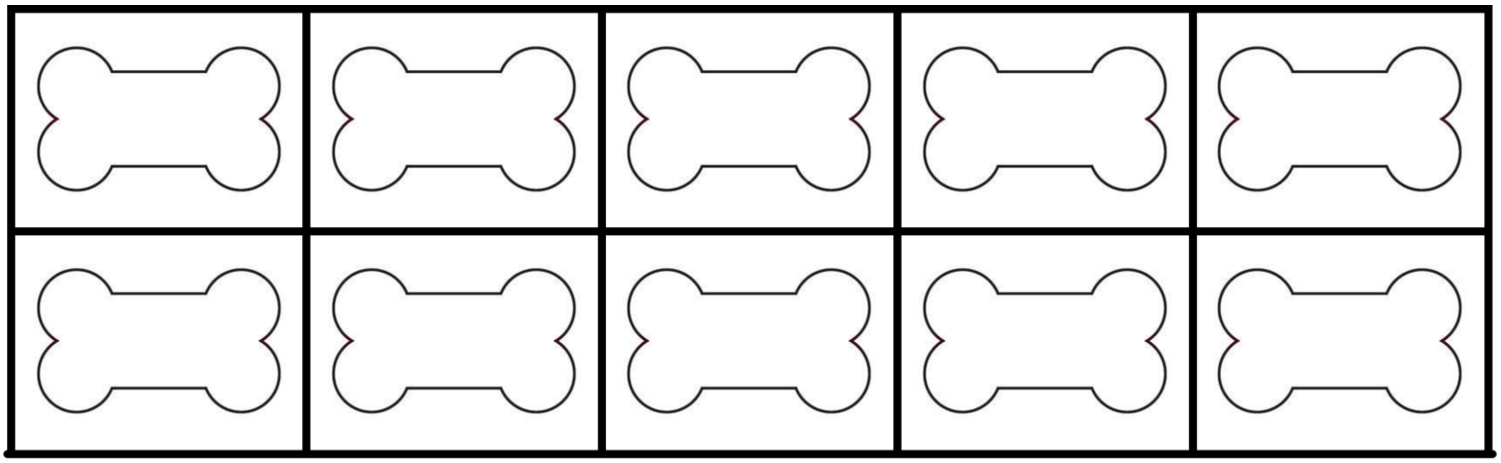

Directions: Use the bone picture cards to solve the addition problems.

1. 4 + 3 = _____ 2. 6+ 3 = _____

3. 4 + 1 = _____ 4. 6 + 4 = _____

5. 2 + 3 = _____ 6. 2 + 0 = _____

7. 6 + 1 = _____ 8. 7 + 2 = _____

9. 5 + 5 = _____ 10. 9 + 1 = _____

©Tara West 2012

Check out these fabulous Common Core finds at my TpT Store!

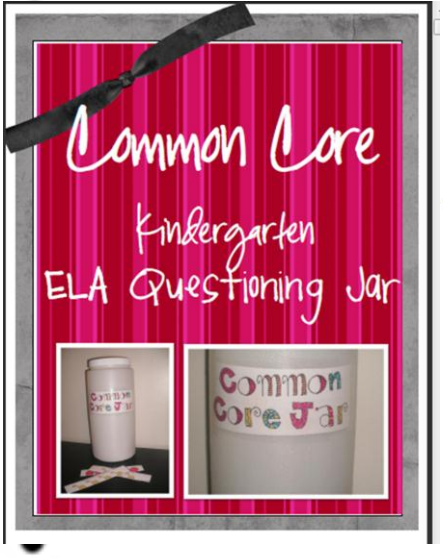

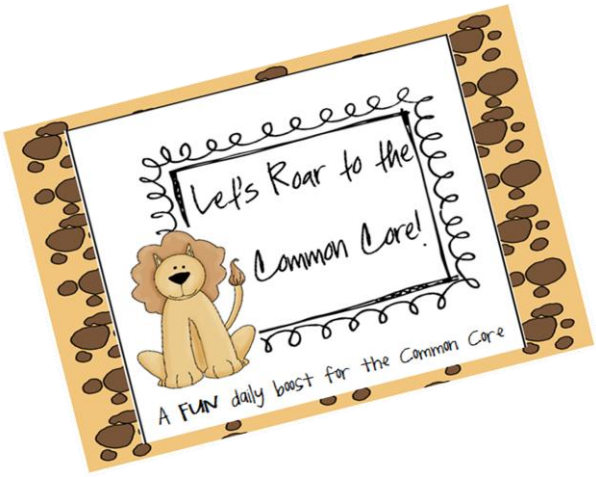

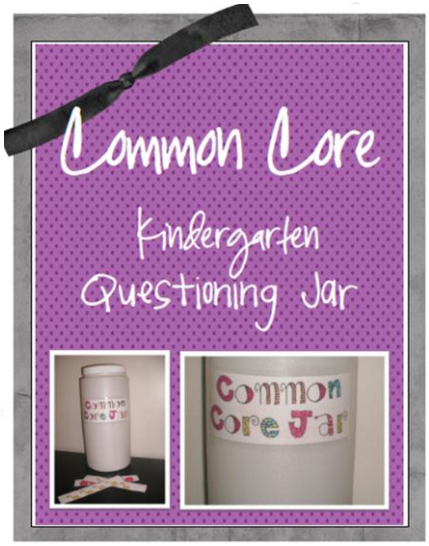

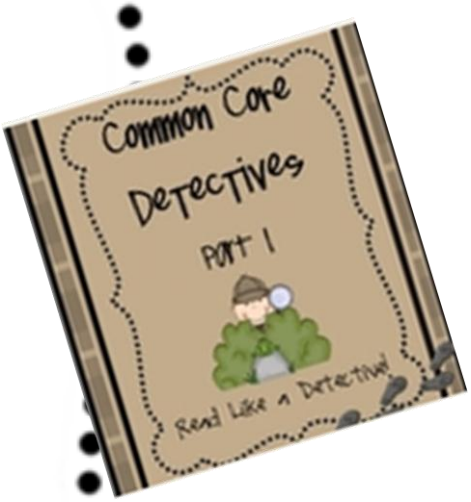

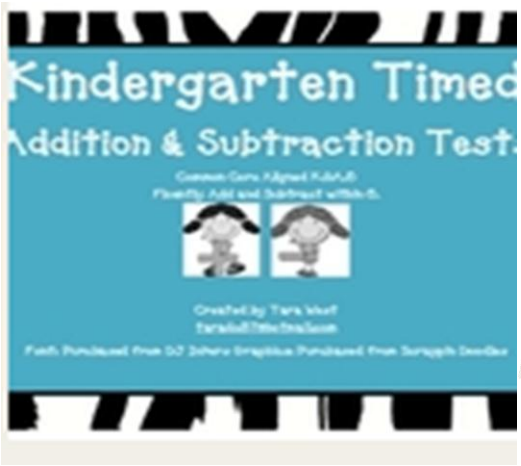

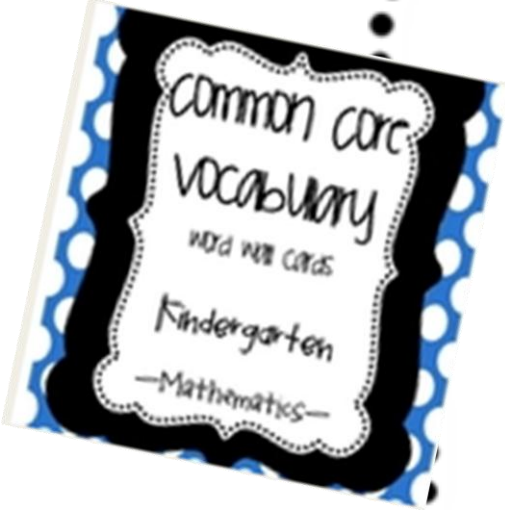

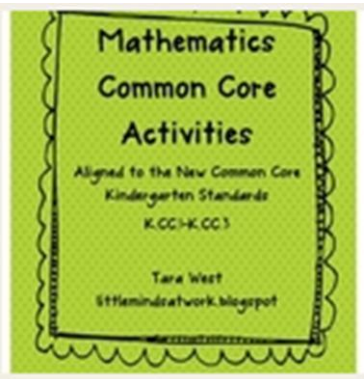

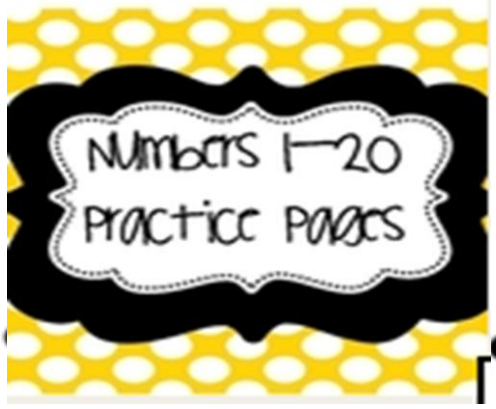

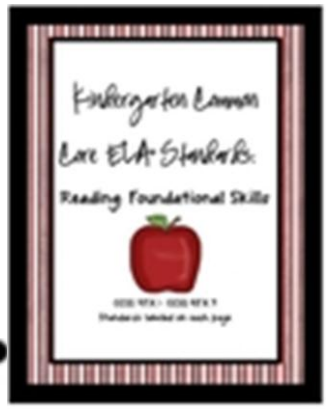

Thanks for downloading my product!

Visit my blog:

www.littlemindsatwork.blogspot.com

Little Minds at Work
A Kindergarten Kind of World

Graphics & Fonts:

free handwriting fonts
kevinandamanda.com/fonts

Print Candee
DIGITAL CLIP ART & CRAFT STORE

A-Manda Creation

Dotted Border for worksheets:
free download from Tracee Oman TPT